Control and Coordination

THEORY QUESTIONS

1 Mark:

1. How is the spinal cord protected in the human body? [CBSE 2010]
2. Which organ secretes a hormone when the blood sugar rises? Name a digestive enzyme released by this organ. [CBSE Sample Paper, 2008]
3.

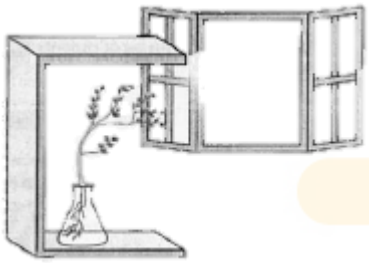

What does the given experimental set-up demonstrate?

[CBSE Sample Paper, 2008]

4. A particular hormone requires iodine for its synthesis. Name the endocrine gland which secretes this hormone and state its location in the human body. [CBSE Sample Paper, 2008]
5. Name any two types of tropism. [CBSE Sample Paper, 2010]

2 Marks:

1. What are hormones? Name the hormone secreted by thyroid and state its function. [CBSE 2010]
2.

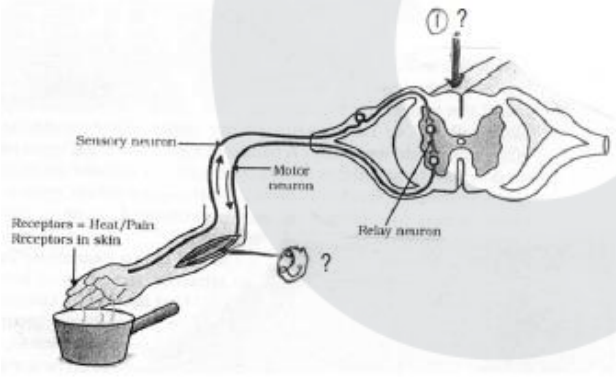

I. Label the two parts indicated by question marks and labelled 1 and 2 in the diagram.
   II. Suggest a suitable caption or heading for the diagram.

[CBSE Sample Paper, 2008]

3.

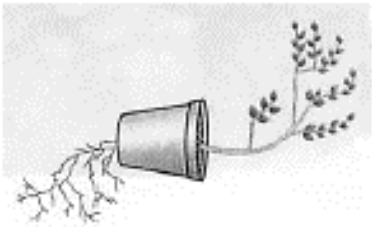

The given experimental set up tests the response of different parts of plant towards gravity. Use scientific terms for the conclusions.

[CBSE Sample Paper, 2008]

3 Marks:

1. What is 'phototropism'? How does it occur in plants? Describe an activity to demonstrate phototropism. [CBSE 2009]

2.

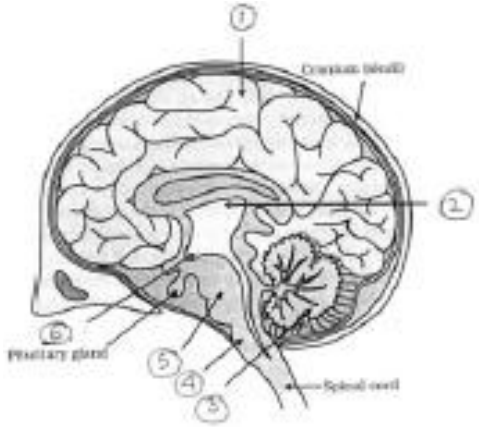

Label parts 1 to 6 in the given figure of the brain

[CBSE Sample Paper, 2008]

5 Marks:

1. A) Draw the structure of a neuron and label the following on it: [CBSE 2008]
   Nucleus, Dendrite, Cell body and Axon
   B) Name the part of neuron:
      I. where information is acquired.
      II. through which information travels as an electrical impulse.

2. A) Draw a neat diagram of human brain and [CBSE Sample Paper, 2017]
      I. Label Medulla and Cerebellum
      II. Write the functions of the above mentioned parts
   B) "Both overproduction and underproduction of Growth hormone leads to disorders in the body." Explain.